Cambridge Assessment International Education

Cambridge IGCSE™ (9–1)

CO-ORDINATED SCIENCES **0973/11**

Paper 1 Multiple Choice (Core) **May/June 2021**

45 minutes

You must answer on the multiple choice answer sheet.

You will need: Multiple choice answer sheet
Soft clean eraser
Soft pencil (type B or HB is recommended)

INSTRUCTIONS

- There are **forty** questions on this paper. Answer **all** questions.
- For each question there are four possible answers **A**, **B**, **C** and **D**. Choose the **one** you consider correct and record your choice in soft pencil on the multiple choice answer sheet.
- Follow the instructions on the multiple choice answer sheet.
- Write in soft pencil.
- Write your name, centre number and candidate number on the multiple choice answer sheet in the spaces provided unless this has been done for you.
- Do **not** use correction fluid.
- Do **not** write on any bar codes.
- You may use a calculator.

INFORMATION

- The total mark for this paper is 40.
- Each correct answer will score one mark.
- Any rough working should be done on this question paper.
- The Periodic Table is printed in the question paper.

This document has **20** pages. Any blank pages are indicated.

IB21 06_0973_11/FP
© UCLES 2021

1 What is respiration?

A breakdown of food by enzymes in the alimentary canal

B breathing to supply oxygen to cells

C release of carbon dioxide from the lungs

D release of energy for body activities

2

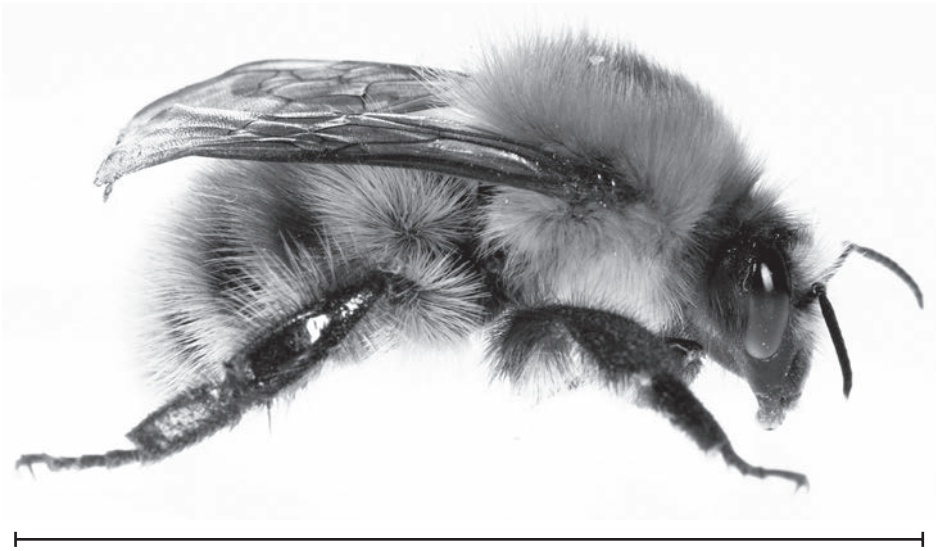

The photograph shows a bumble bee at a magnification of ×6. The line shows the length of the bumble bee.

What is the actual length of the bumble bee?

A 0.05 mm **B** 20 mm **C** 126 mm **D** 720 mm

3 Three food tests are carried out on a sample of food. The results are shown in the table.

food test	final colour
Benedict's	blue
biuret	blue
iodine	blue-black

From these results, which nutrient is in the food?

A reducing sugar

B protein

C starch

D vitamin C

4 What is an enzyme?

A a carbohydrate that speeds up the rate of a reaction

B a carbohydrate that alters the activity of a target organ

C a protein that alters the activity of a target organ

D a protein that speeds up the rate of a reaction

5

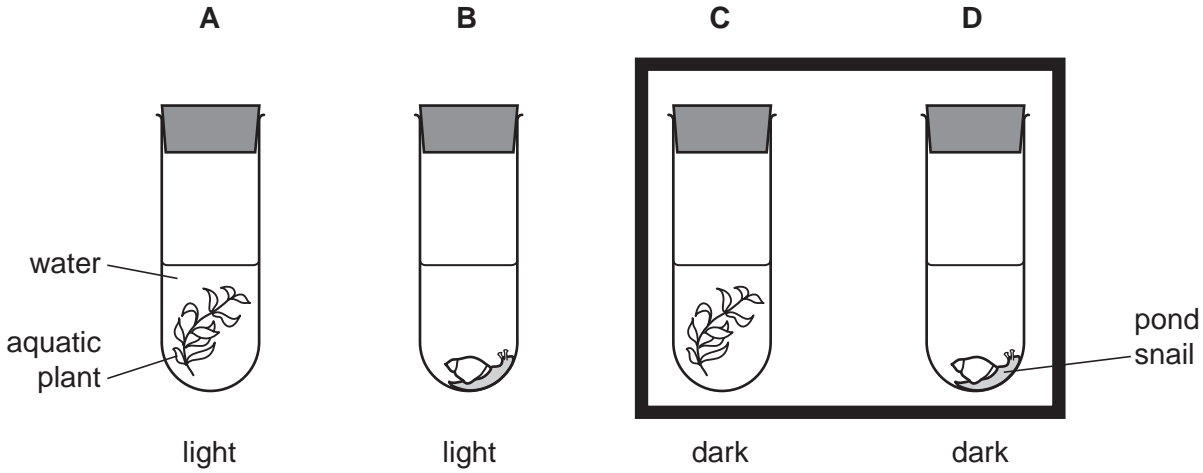

Four test-tubes were set up as shown.

Which test-tube will contain the most dissolved oxygen after 24 hours?

6 Which term is defined as the movement of digested food molecules into the cells of the body where they are used?

A assimilation

B absorption

C egestion

D ingestion

7

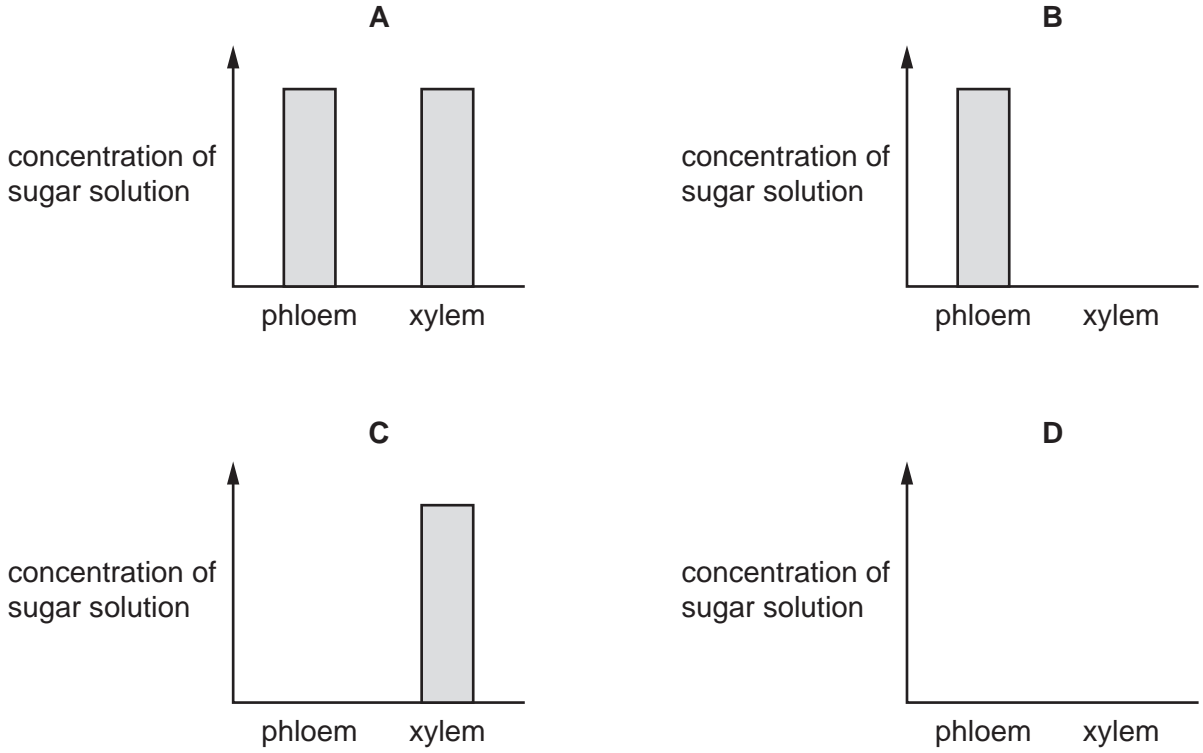

Which graph shows the concentration of sugar solution found in phloem and xylem?

8 A child blows into a rubber balloon.

What is the percentage of oxygen inside the balloon?

A 0% **B** 4% **C** 16% **D** 21%

9 What is homeostasis?

A keeping internal conditions constant

B keeping the body at the same temperature as the environment

C sweating to keep the body warm

D vasoconstriction of arterioles to increase heat loss

10

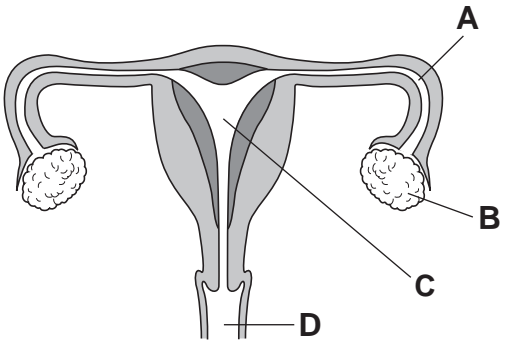

The diagram shows the female reproductive system.

Where does fertilisation usually occur?

11 Cystic fibrosis is an inherited condition caused by a recessive allele.

A man and woman have a child who has cystic fibrosis. Neither parent has the condition.

What is the probability of their next child also having cystic fibrosis?

A 0% **B** 25% **C** 50% **D** 75%

12 Dung beetles lay their eggs in the faeces of plant-eating mammals like buffalo. Both the adult beetles and their young stages eat the **undigested** food in the faeces.

Which diagram shows this food relationship?

A buffalo → dung beetles; buffalo → grass

B dung beetles → grass → buffalo

C grass → dung beetles → buffalo

D grass → buffalo; grass → dung beetles

13 What does **not** contribute to the carbon cycle?

A combustion

B deforestation

C transpiration

D photosynthesis

14

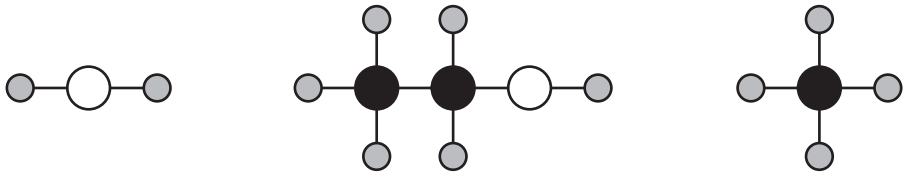

The structures of some substances are shown.

water ethanol methane

Which row shows the total number of different elements and the total number of atoms in the three structures?

	total number of different elements	total number of atoms
A	3	9
B	3	17
C	7	9
D	7	17

15 Pure substance X has a melting point of 110 °C.

The melting point ranges of four impure samples of substance X are measured.

What is the melting point range of the most impure sample of substance X?

	melting point / °C
A	81–85
B	86–92
C	98–99
D	102–110

16 Which statement about a carbon dioxide molecule is correct?

A It is composed of metallic elements, which are covalently bonded.

B It is composed of metallic elements, which are ionically bonded.

C It is composed of non-metallic elements, which are covalently bonded.

D It is composed of non-metallic elements, which are ionically bonded.

17

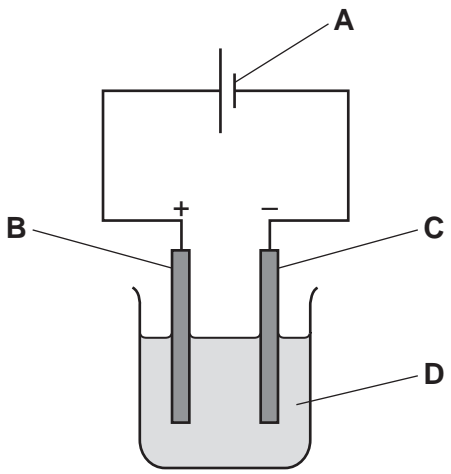

Apparatus used for electrolysis is shown.

Which label identifies the electrolyte?

18 The catalytic converter in the exhaust of a car brings about the reaction shown.

$$2NO + 2CO \rightarrow 2CO_2 + N_2$$

Which row about this reaction is correct?

	oxidation	reduction
A	✓	✓
B	✓	✗
C	✗	✓
D	✗	✗

key
✓ = occurs
✗ = does not occur

19 Three different tests are carried out on an aqueous solution of substance X.

The results are shown.

test	result
add a few drops of aqueous sodium hydroxide	blue precipitate
add acidified aqueous silver nitrate	no precipitate
add acidified aqueous barium nitrate	white precipitate

What is X?

A copper(II) chloride

B copper(II) sulfate

C iron(II) chloride

D iron(II) sulfate

20 What reacts with ammonia gas?

	hydrochloric acid	sodium hydroxide
A	✓	✓
B	✓	✗
C	✗	✓
D	✗	✗

key

✓ = reacts

✗ = does not react

21 Substance Q is added to cold water. It floats on the water and hydrogen gas is made.

What is Q?

A iodine

B lithium

C magnesium

D zinc

22 Which statements describe carbon?

1 It forms basic oxides.

2 It is used as an electrode in electrolysis.

3 It is used to extract iron from its ore.

A 1, 2 and 3 **B** 1 and 2 only **C** 1 and 3 only **D** 2 and 3 only

23

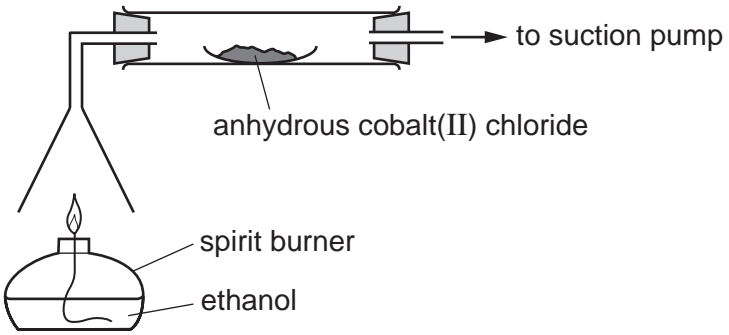

The apparatus used to investigate the combustion of ethanol is shown.

The products of combustion are passed over anhydrous cobalt(II) chloride.

How does the colour of the cobalt(II) chloride change during the investigation?

A blue to pink

B blue to white

C pink to blue

D white to blue

24 Other than hydrogen and oxygen, which substance provides only **one** of the essential elements for plant growth?

A K_3PO_4 **B** KNO_3 **C** $(NH_4)_3PO_4$ **D** NH_4NO_3

25 What is the chemical name for lime?

A calcium carbonate

B calcium hydroxide

C calcium oxide

D calcium sulfate

26 What is the main constituent of natural gas?

A ethane

B ethanol

C ethene

D methane

27 Which row shows the structure of the monomer used to make poly(ethene) and the structure of a section of poly(ethene)?

	monomer	section of poly(ethene)
A	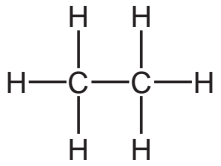	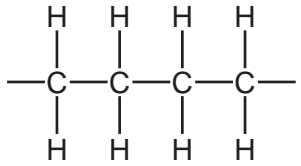
B	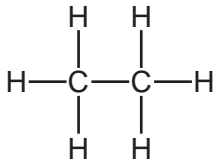	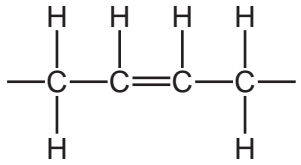
C	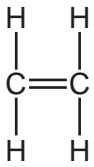	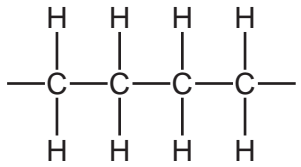
D	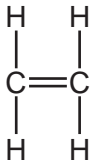	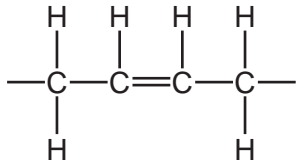

28

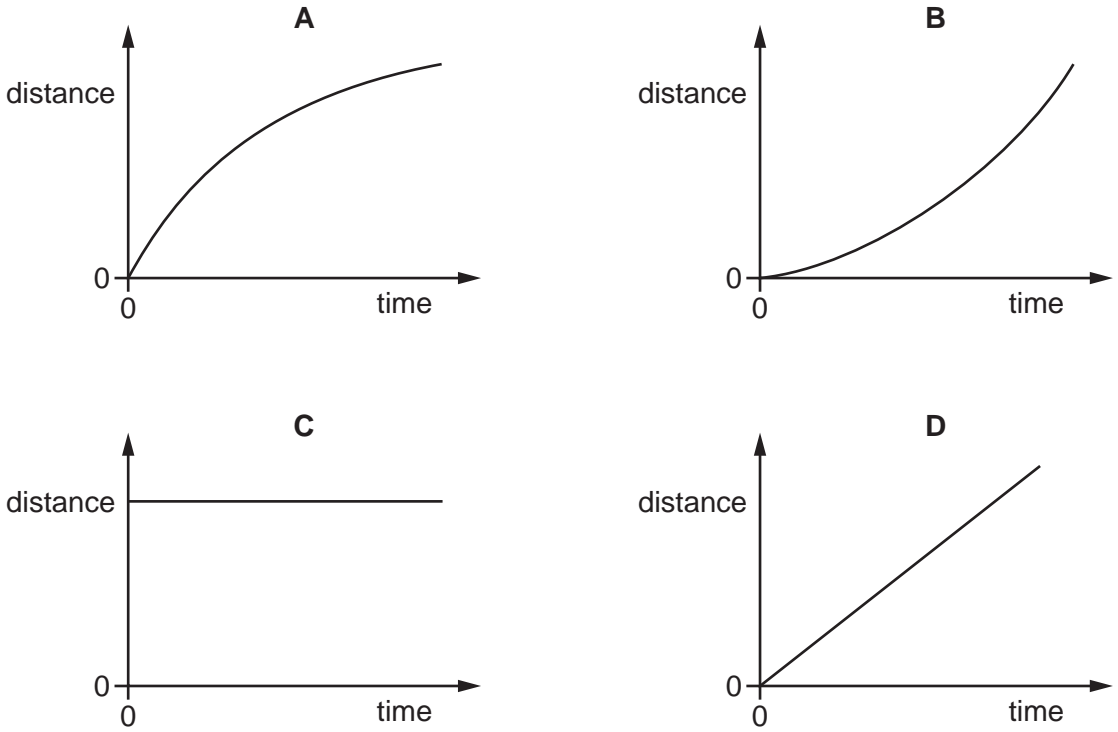

Which distance–time graph represents an object that is decelerating?

29 A vehicle moves a total distance of 300 m in 40 seconds.

What is its average speed?

A 0.13 m/s **B** 7.5 m/s **C** 340 m/s **D** 12 000 m/s

30 Which statement applies to a system in equilibrium?

A There is a resultant force and there is a resultant turning effect on the system.

B There is a resultant force but there is no resultant turning effect on the system.

C There is no resultant force but there is a resultant turning effect on the system.

D There is no resultant force and there is no resultant turning effect on the system.

31

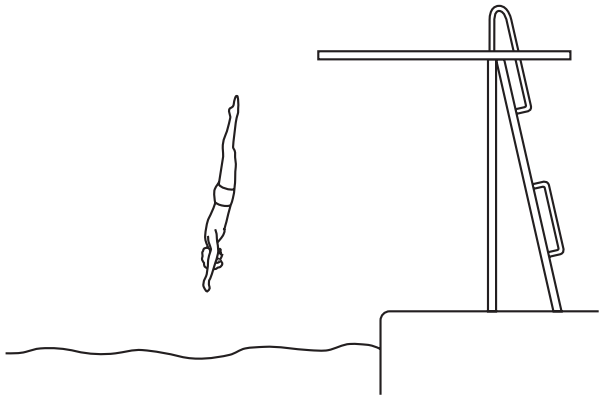

The diagram shows a man diving into water.

Which form of energy is increasing as he accelerates downwards through the air?

A chemical

B elastic potential (strain)

C gravitational potential

D kinetic

32 Which two quantities are used to calculate power?

A distance moved and time taken

B speed and distance moved

C work done and speed

D work done and time taken

33 Which row shows a good thermal conductor and a bad thermal conductor?

	good conductor	bad conductor
A	copper	air
B	copper	silver
C	water	air
D	water	silver

34

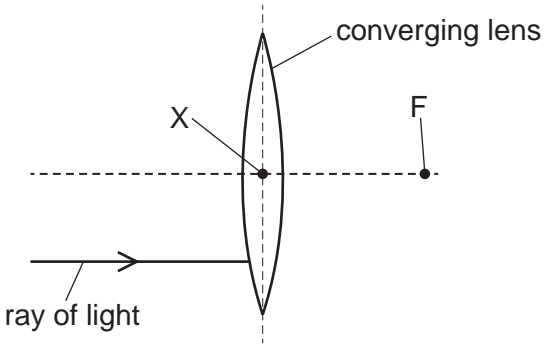

The diagram shows a ray of light striking a converging lens.

What happens to the ray after it passes through the lens?

A It continues in its original direction.

B It travels away from the principal focus F of the lens.

C It travels towards the centre X of the lens.

D It travels towards the principal focus F of the lens.

35

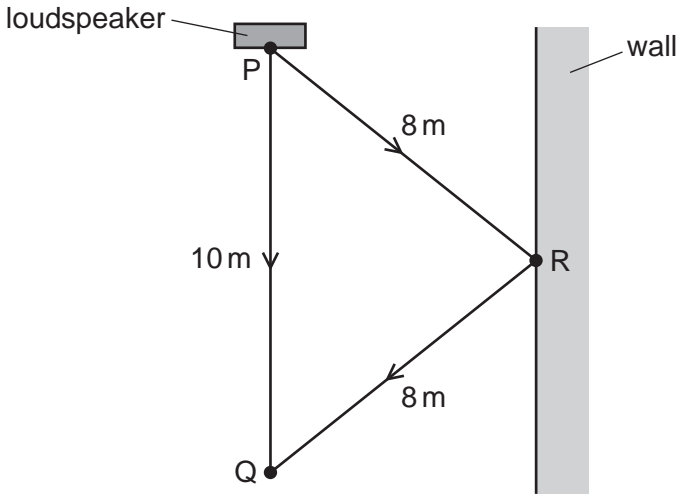

Sound from a loudspeaker at P travels directly to Q. Sound also reaches Q after being reflected from a wall at R.

The speed of sound is 330 m / s.

What is the **difference** in time for sound to travel from P to Q by the two routes?

A $\left(\frac{6}{330}\right)$ s **B** $\left(\frac{16}{330}\right)$ s **C** (6×330) s **D** (16×330) s

36 Which circuit shows an ammeter that measures the current in the lamp and a voltmeter that measures the potential difference (p.d.) across the lamp?

A

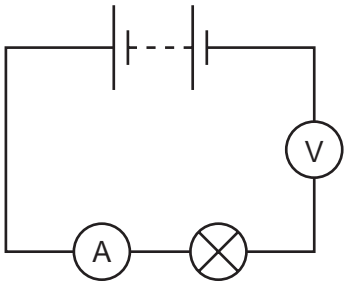

B

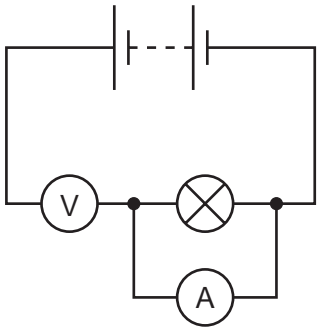

C

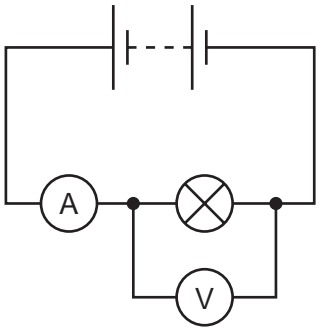

D

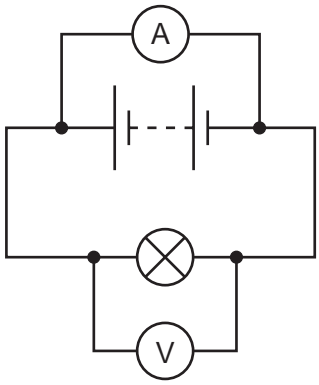

37

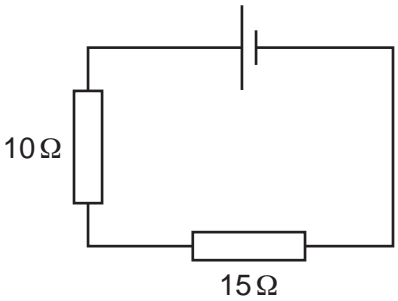

A student connects a circuit as shown.

What is the total resistance of the circuit?

A 5.0 Ω **B** 10 Ω **C** 15 Ω **D** 25 Ω

38

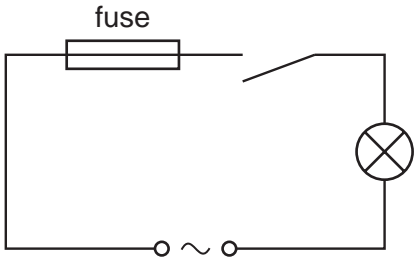

A student connects the circuit shown.

When the switch is closed the fuse blows and stops the current.

What is a possible reason for this?

A The current rating of the fuse is too high.

B The current is too large.

C The lamp is too dim.

D The voltage is too small.

39 The diagrams each show a wire carrying a current in the direction of the arrow.

Which diagram shows the pattern and the direction of the magnetic field around the wire?

A

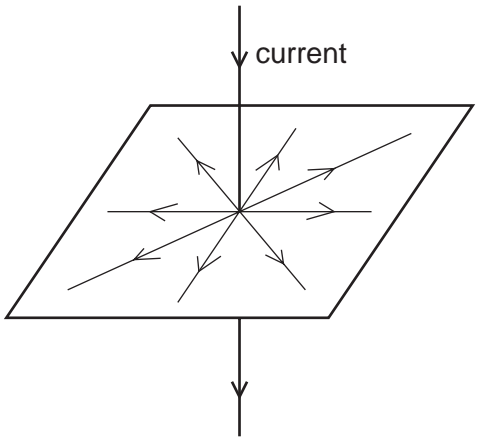

B

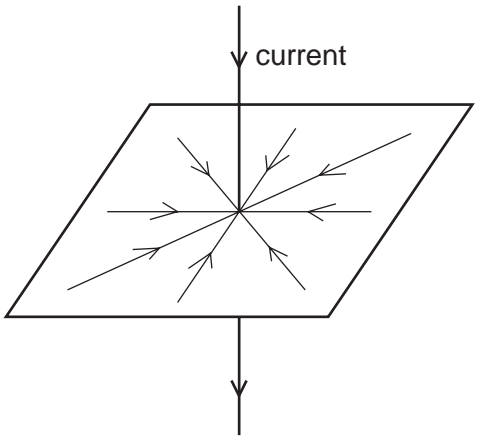

C

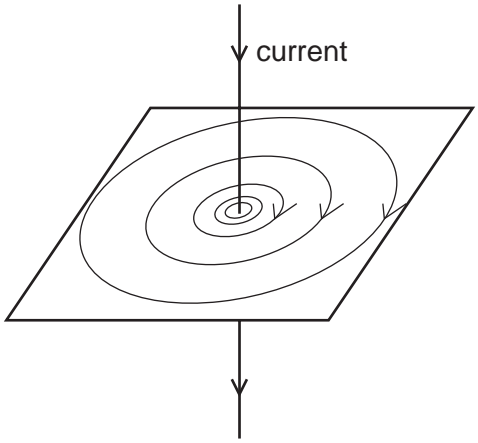

D

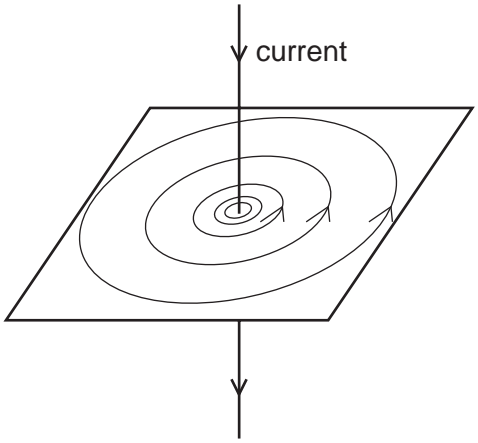

40 A radioactive nucleus emits a β-particle.

What happens to the proton number (atomic number) of the nucleus?

A It stays the same.

B It increases by 1.

C It decreases by 2.

D It decreases by 4.

BLANK PAGE

BLANK PAGE

BLANK PAGE

Permission to reproduce items where third-party owned material protected by copyright is included has been sought and cleared where possible. Every reasonable effort has been made by the publisher (UCLES) to trace copyright holders, but if any items requiring clearance have unwittingly been included, the publisher will be pleased to make amends at the earliest possible opportunity.

To avoid the issue of disclosure of answer-related information to candidates, all copyright acknowledgements are reproduced online in the Cambridge Assessment International Education Copyright Acknowledgements Booklet. This is produced for each series of examinations and is freely available to download at www.cambridgeinternational.org after the live examination series.

Cambridge Assessment International Education is part of the Cambridge Assessment Group. Cambridge Assessment is the brand name of the University of Cambridge Local Examinations Syndicate (UCLES), which itself is a department of the University of Cambridge.

© UCLES 2021

The Periodic Table of Elements

Key

atomic number
atomic symbol
name
relative atomic mass

Group I	Group II											Group III	Group IV	Group V	Group VI	Group VII	Group VIII
							1 **H** hydrogen 1										2 **He** helium 4
3 **Li** lithium 7	4 **Be** beryllium 9											5 **B** boron 11	6 **C** carbon 12	7 **N** nitrogen 14	8 **O** oxygen 16	9 **F** fluorine 19	10 **Ne** neon 20
11 **Na** sodium 23	12 **Mg** magnesium 24											13 **Al** aluminium 27	14 **Si** silicon 28	15 **P** phosphorus 31	16 **S** sulfur 32	17 **Cl** chlorine 35.5	18 **Ar** argon 40
19 **K** potassium 39	20 **Ca** calcium 40	21 **Sc** scandium 45	22 **Ti** titanium 48	23 **V** vanadium 51	24 **Cr** chromium 52	25 **Mn** manganese 55	26 **Fe** iron 56	27 **Co** cobalt 59	28 **Ni** nickel 59	29 **Cu** copper 64	30 **Zn** zinc 65	31 **Ga** gallium 70	32 **Ge** germanium 73	33 **As** arsenic 75	34 **Se** selenium 79	35 **Br** bromine 80	36 **Kr** krypton 84
37 **Rb** rubidium 85	38 **Sr** strontium 88	39 **Y** yttrium 89	40 **Zr** zirconium 91	41 **Nb** niobium 93	42 **Mo** molybdenum 96	43 **Tc** technetium –	44 **Ru** ruthenium 101	45 **Rh** rhodium 103	46 **Pd** palladium 106	47 **Ag** silver 108	48 **Cd** cadmium 112	49 **In** indium 115	50 **Sn** tin 119	51 **Sb** antimony 122	52 **Te** tellurium 128	53 **I** iodine 127	54 **Xe** xenon 131
55 **Cs** caesium 133	56 **Ba** barium 137	57–71 lanthanoids	72 **Hf** hafnium 178	73 **Ta** tantalum 181	74 **W** tungsten 184	75 **Re** rhenium 186	76 **Os** osmium 190	77 **Ir** iridium 192	78 **Pt** platinum 195	79 **Au** gold 197	80 **Hg** mercury 201	81 **Tl** thallium 204	82 **Pb** lead 207	83 **Bi** bismuth 209	84 **Po** polonium –	85 **At** astatine –	86 **Rn** radon –
87 **Fr** francium –	88 **Ra** radium –	89–103 actinoids	104 **Rf** rutherfordium –	105 **Db** dubnium –	106 **Sg** seaborgium –	107 **Bh** bohrium –	108 **Hs** hassium –	109 **Mt** meitnerium –	110 **Ds** darmstadtium –	111 **Rg** roentgenium –	112 **Cn** copernicium –		114 **Fl** flerovium –		116 **Lv** livermorium –		

lanthanoids	57 **La** lanthanum 139	58 **Ce** cerium 140	59 **Pr** praseodymium 141	60 **Nd** neodymium 144	61 **Pm** promethium –	62 **Sm** samarium 150	63 **Eu** europium 152	64 **Gd** gadolinium 157	65 **Tb** terbium 159	66 **Dy** dysprosium 163	67 **Ho** holmium 165	68 **Er** erbium 167	69 **Tm** thulium 169	70 **Yb** ytterbium 173	71 **Lu** lutetium 175
actinoids	89 **Ac** actinium –	90 **Th** thorium 232	91 **Pa** protactinium 231	92 **U** uranium 238	93 **Np** neptunium –	94 **Pu** plutonium –	95 **Am** americium –	96 **Cm** curium –	97 **Bk** berkelium –	98 **Cf** californium –	99 **Es** einsteinium –	100 **Fm** fermium –	101 **Md** mendelevium –	102 **No** nobelium –	103 **Lr** lawrencium –

The volume of one mole of any gas is 24 dm^3 at room temperature and pressure (r.t.p.).

© UCLES 2021

PMT